Which number is larger? Why?

0.307

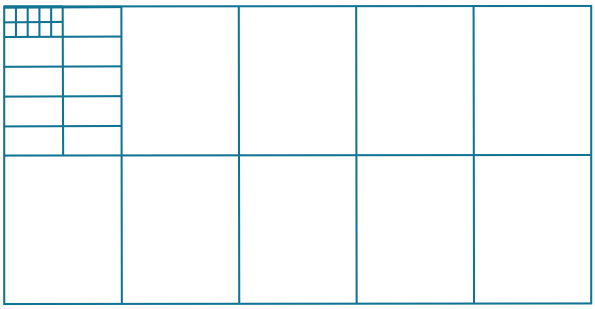

0.370

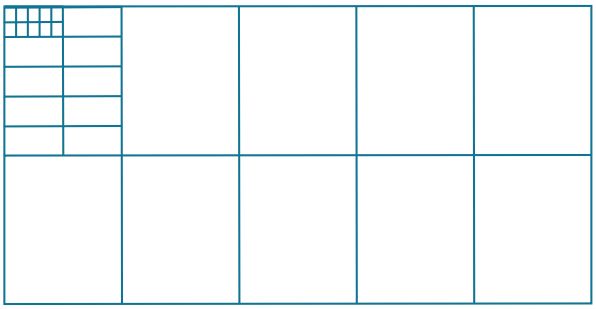

My Reasoning

0._ _ _

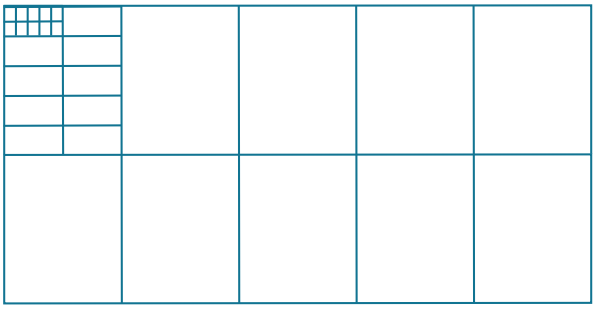

0._ _ _

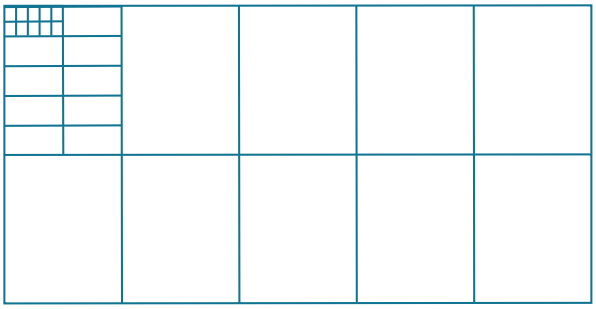

My Reasoning

0._ _ _

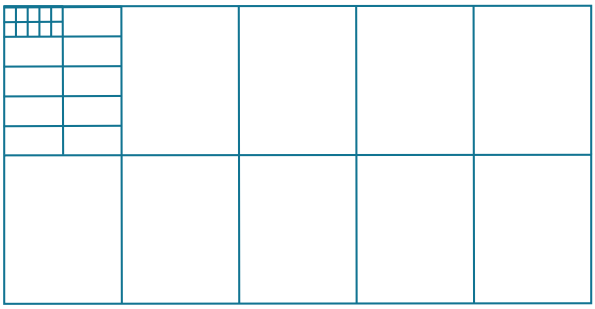

0._ _ _

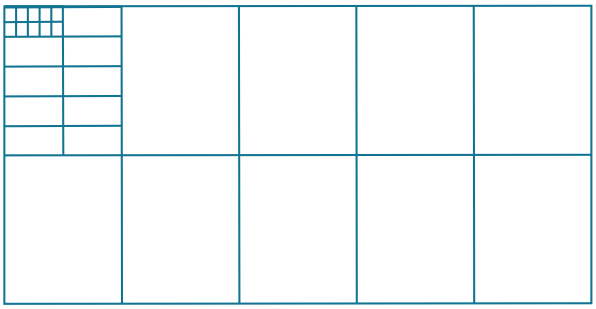

My Reasoning